12-6 Skills Practice

Surface Areas and Volumes of Spheres

Find the surface area of each sphere or hemisphere. Round to the nearest tenth.

1.

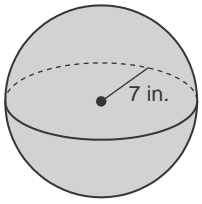

2.

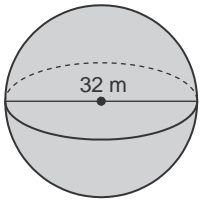

3. hemisphere: radius of great circle = 8 yd

4. sphere: area of great circle ≈ 28.6 in^2

Find the volume of each sphere or hemisphere. Round to the nearest tenth.

5.

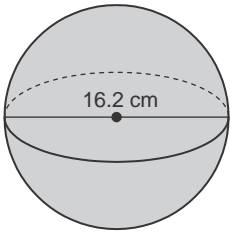

6.

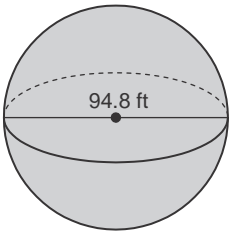

7. hemisphere: diameter = 48 yd

8. sphere: circumference of a great circle ≈ 26 m

9. sphere: diameter = 10 in.