NAME _____ DATE _____ PERIOD _____

12-2 Practice

Surface Areas of Prisms

Find the lateral and surface area of each prism. Round to the nearest tenth if necessary.

1.

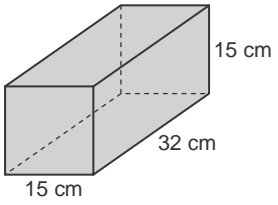

2.

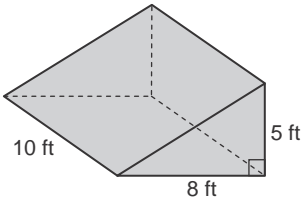

3.

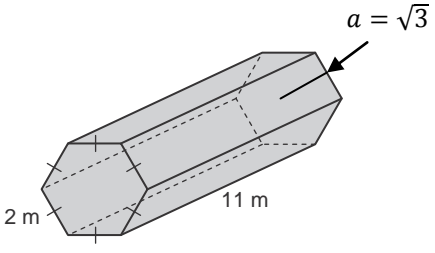

4.

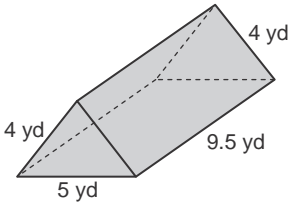

Find the lateral area and surface area of each cylinder. Round to the nearest tenth.

5.

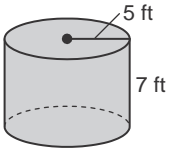

6.

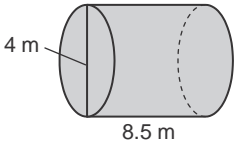

7.

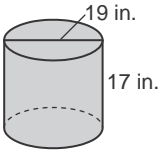

8.

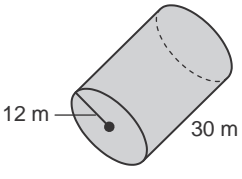

Lesson 12-2